Triads

Name: _____

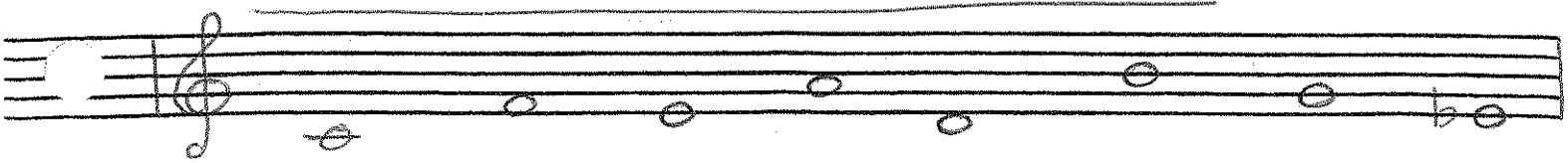

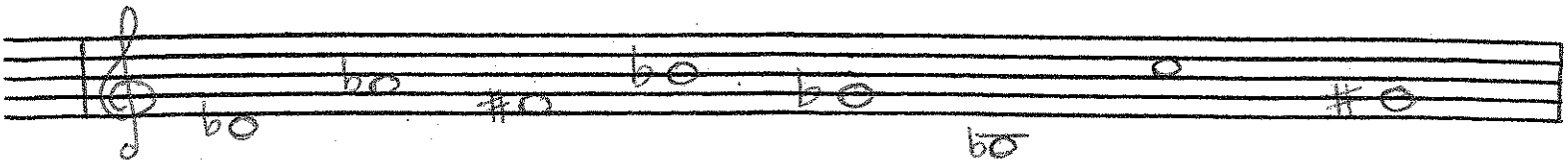

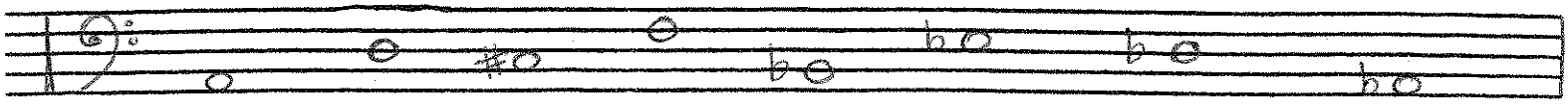

Notate each Major Triad above the pitch:

Notate Each Minor Triad above the pitch:

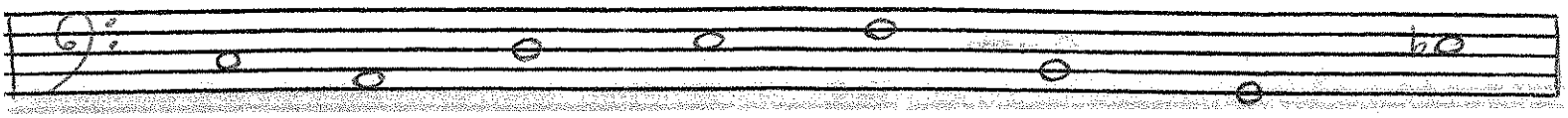

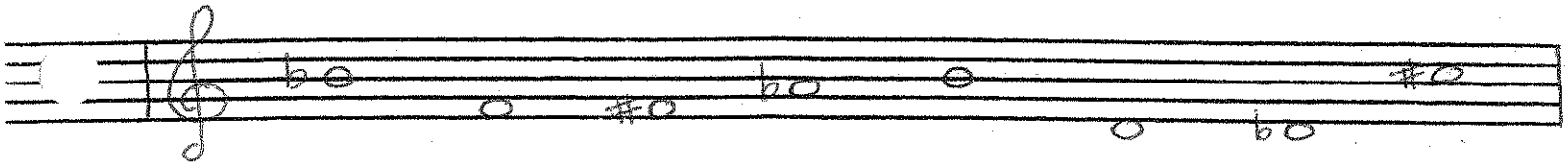

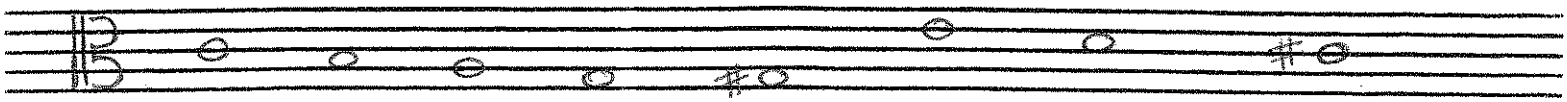

Notate Each Diminished Triad above the pitch:

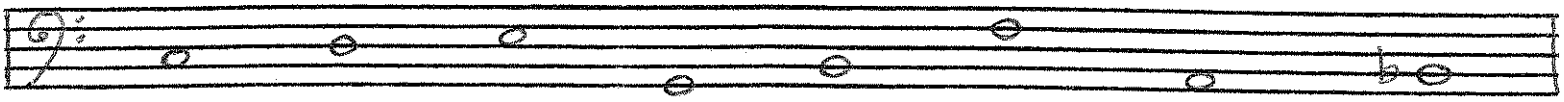

Notate Each Augmented Triad above the pitch:

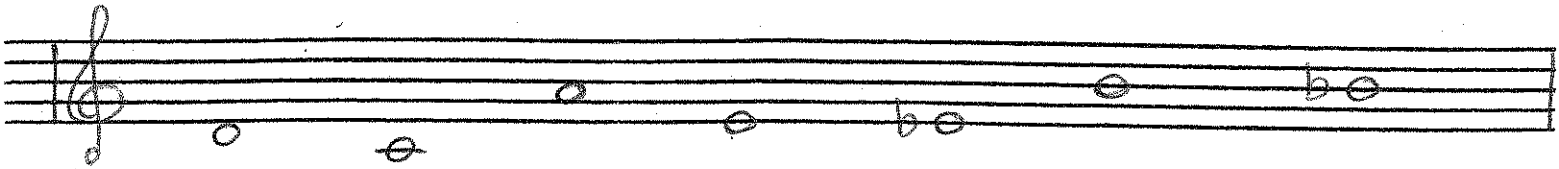

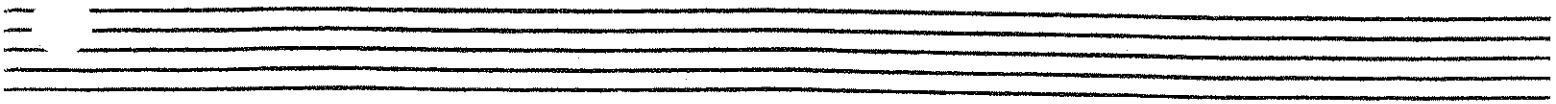